NAME _____ DATE _____

MEASUREMENTS OF VARIOUS OBJECTS

Measurements of animals.

George collected some animal stickers. Use the centimeter cubes to measure the stickers. Write the length of each stickers in the blank.

Example:

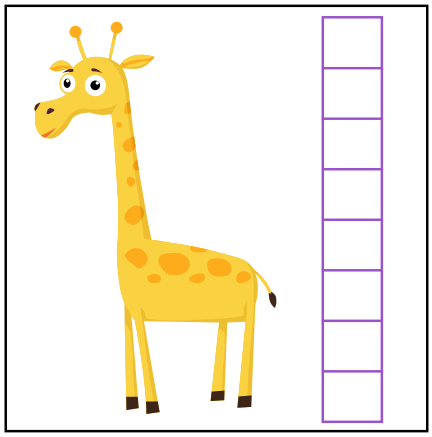

The giraffe sticker is 8 centimeter cubes tall.

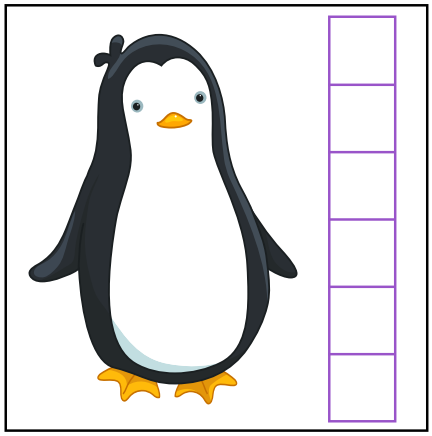

The penguin sticker is ___ centimeter cubes tall.

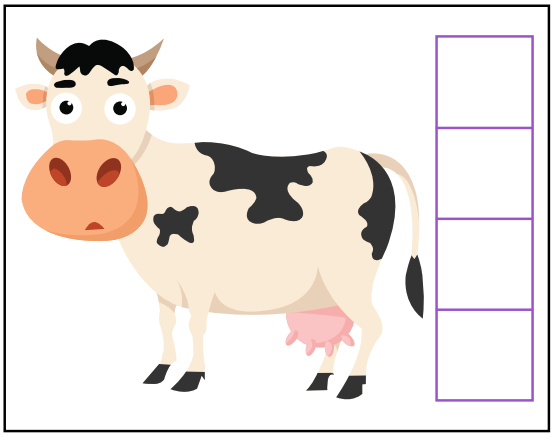

The cow sticker is ___ centimeter cubes tall.

edubuzzkids.com © 2013. All Rights Reserved.